Creating Clocks Name:

Draw the hour and minute hand on the clock so it represents the time shown.

1) 3:45

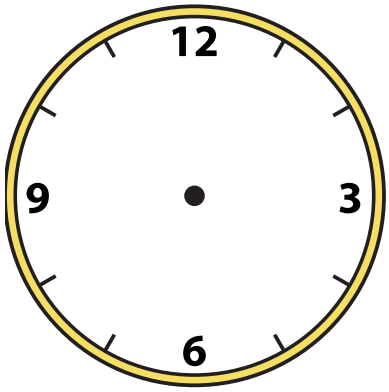

2) 5:30

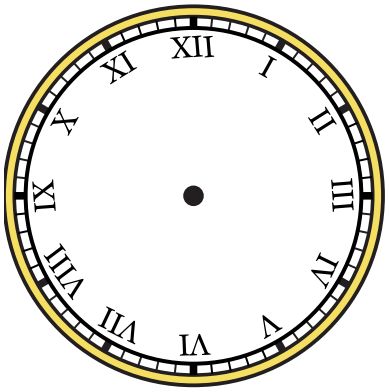

3)

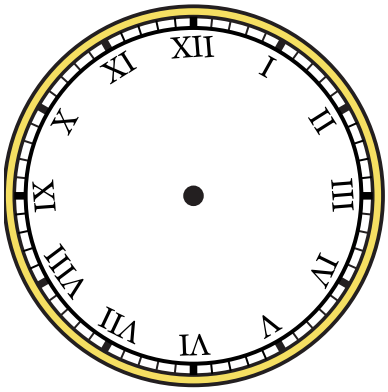

12:45

4) 5:00

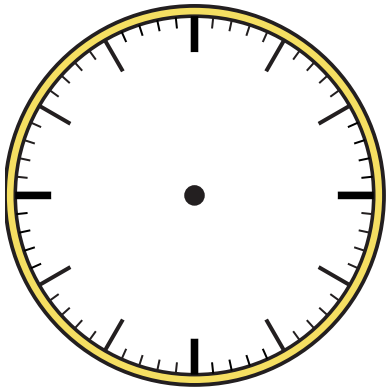

5)

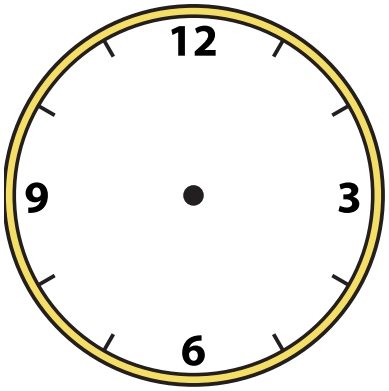

12:30

6) 4:00

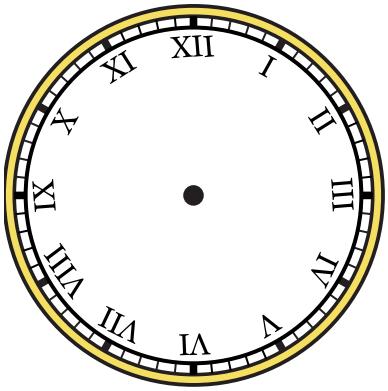

7)

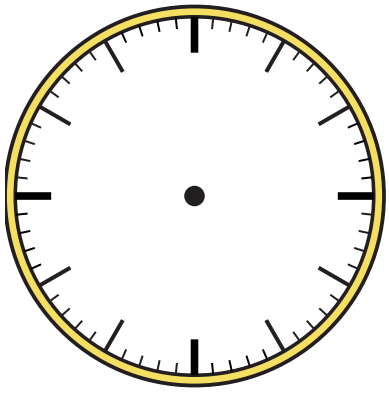

12:00

8) 6:45

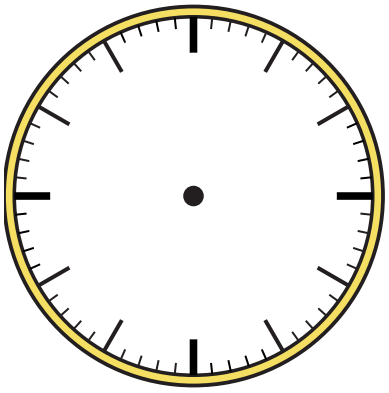

9) 6:30

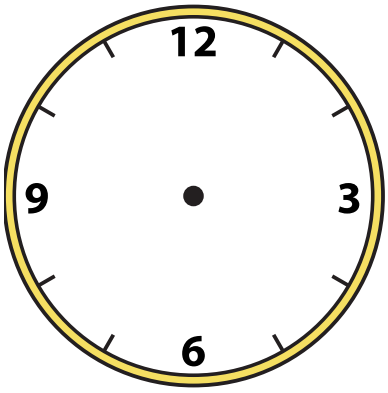

Creating Clocks Name: **Answer Key**

Draw the hour and minute hand on the clock so it represents the time shown.

1) 3:45

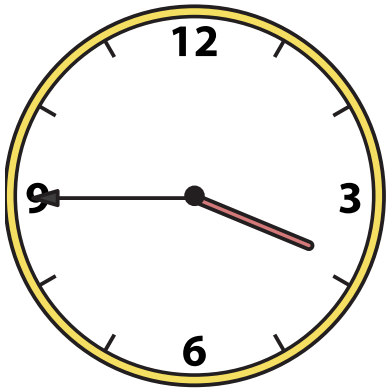

2) 5:30

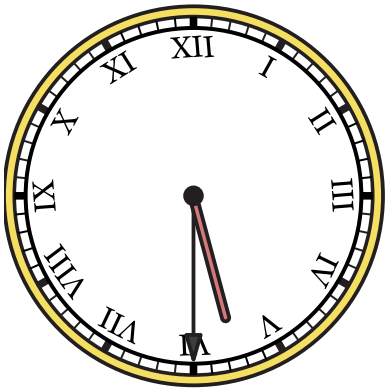

3)

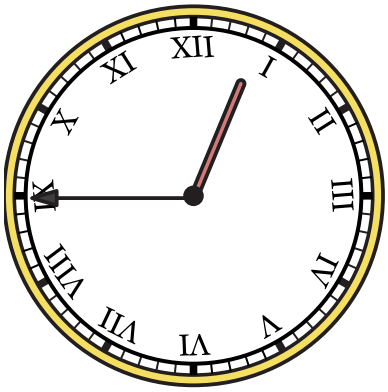

12:45

4) 5:00

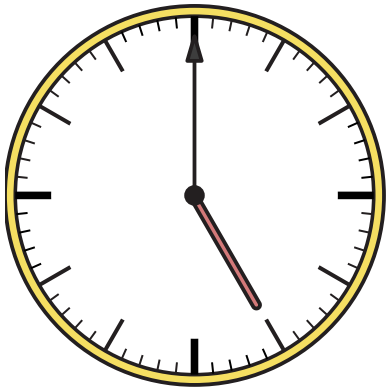

5)

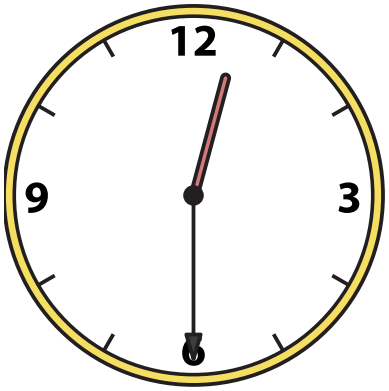

12:30

6) 4:00

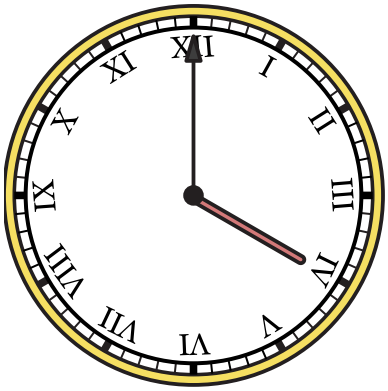

7)

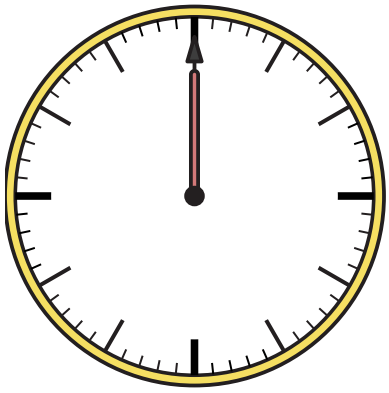

12:00

8) 6:45

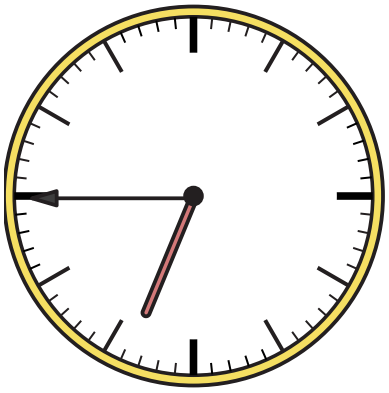

9) 6:30

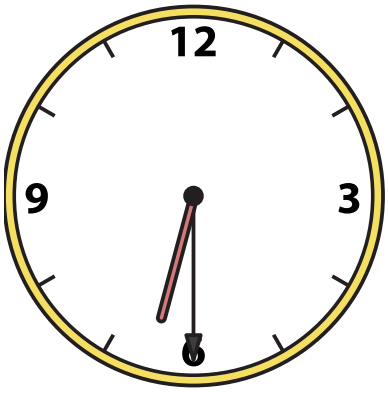

1-9	89	78	67	56	44	33	22	11	0